Przelicz zwierzęta i zaznacz właściwą liczbę.

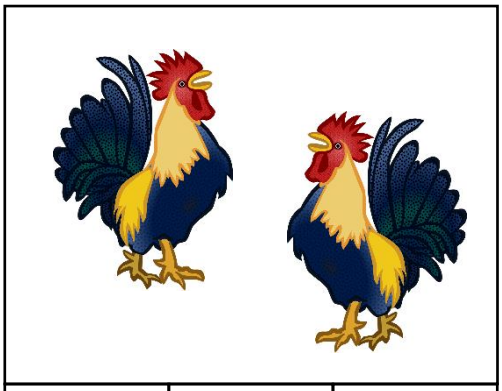

1	2	3

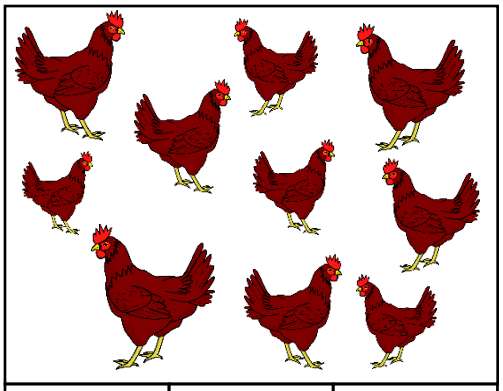

10	8	6

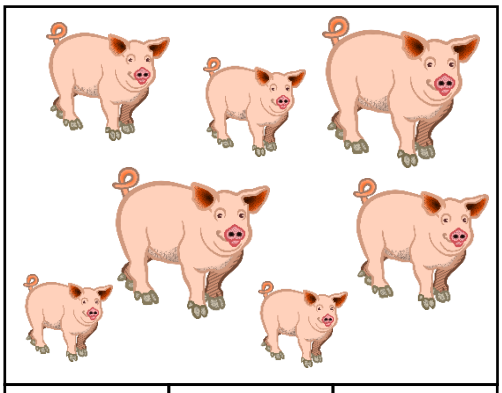

9	8	7

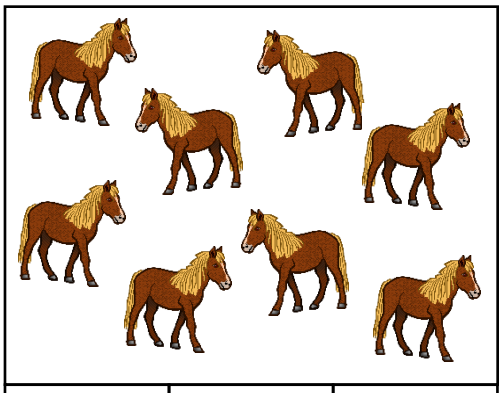

8	7	6

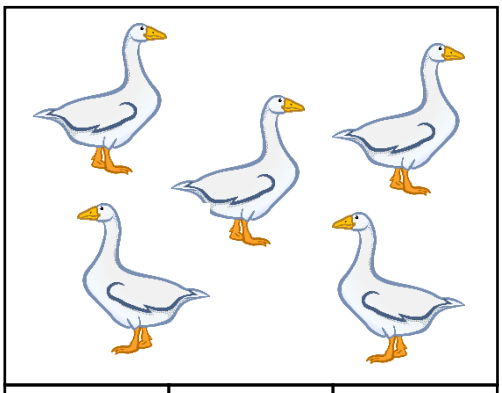

8	5	3

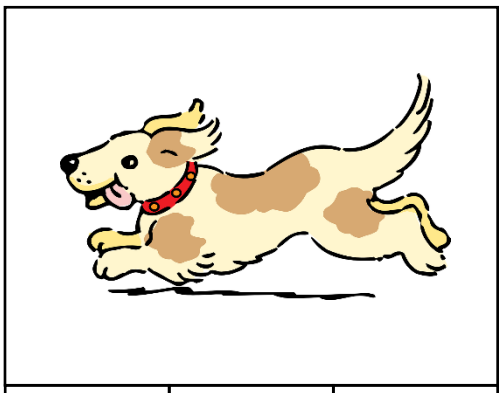

1	2	3

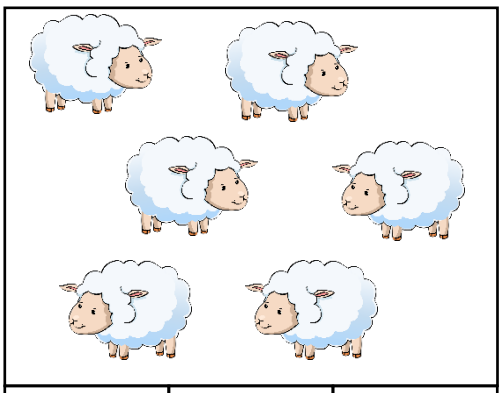

5	6	7

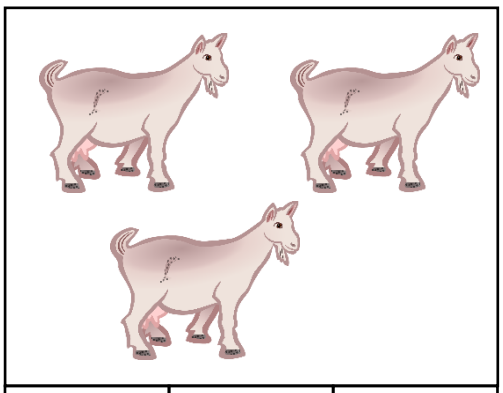

1	2	3

Określ gdzie jest więcej, a gdzie mniej zwierząt. Wstaw odpowiedni znak.

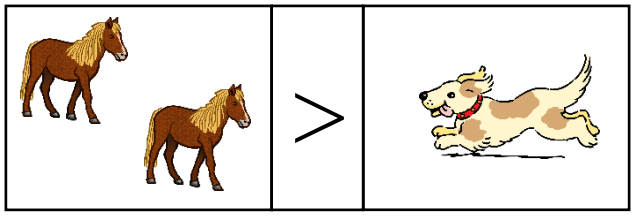

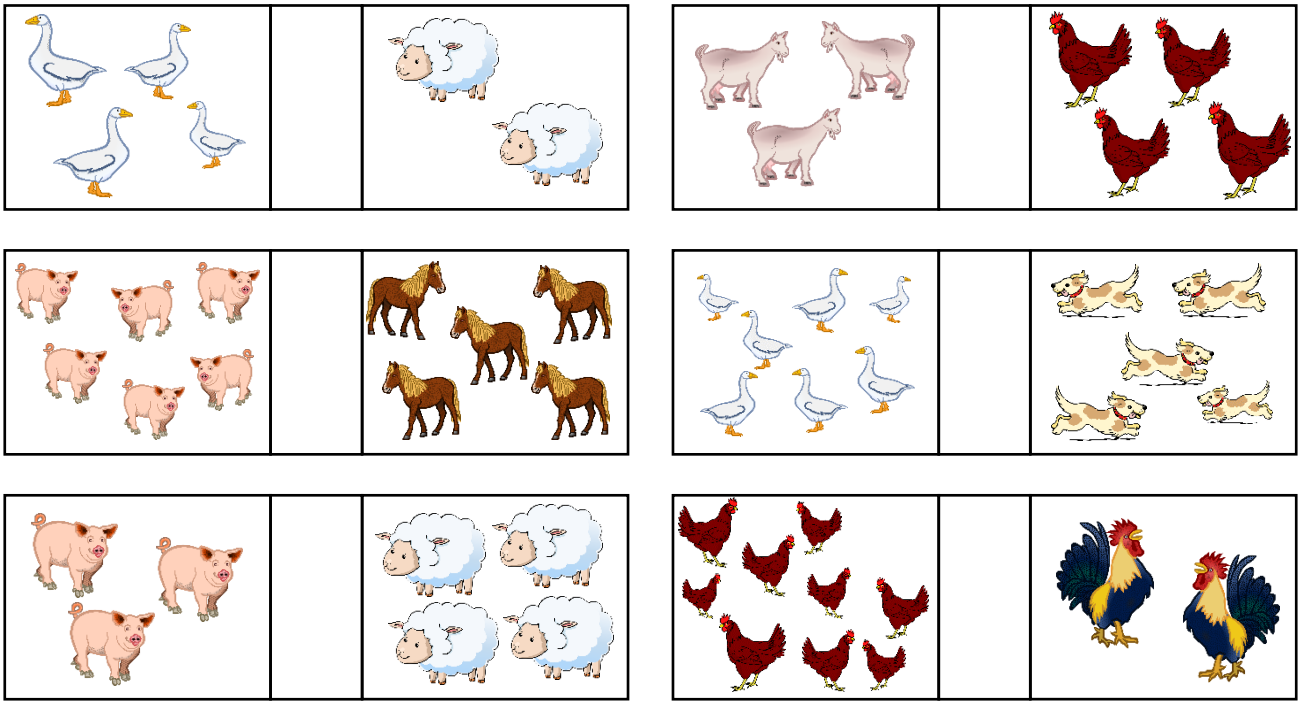

Rysuj po śladzie.

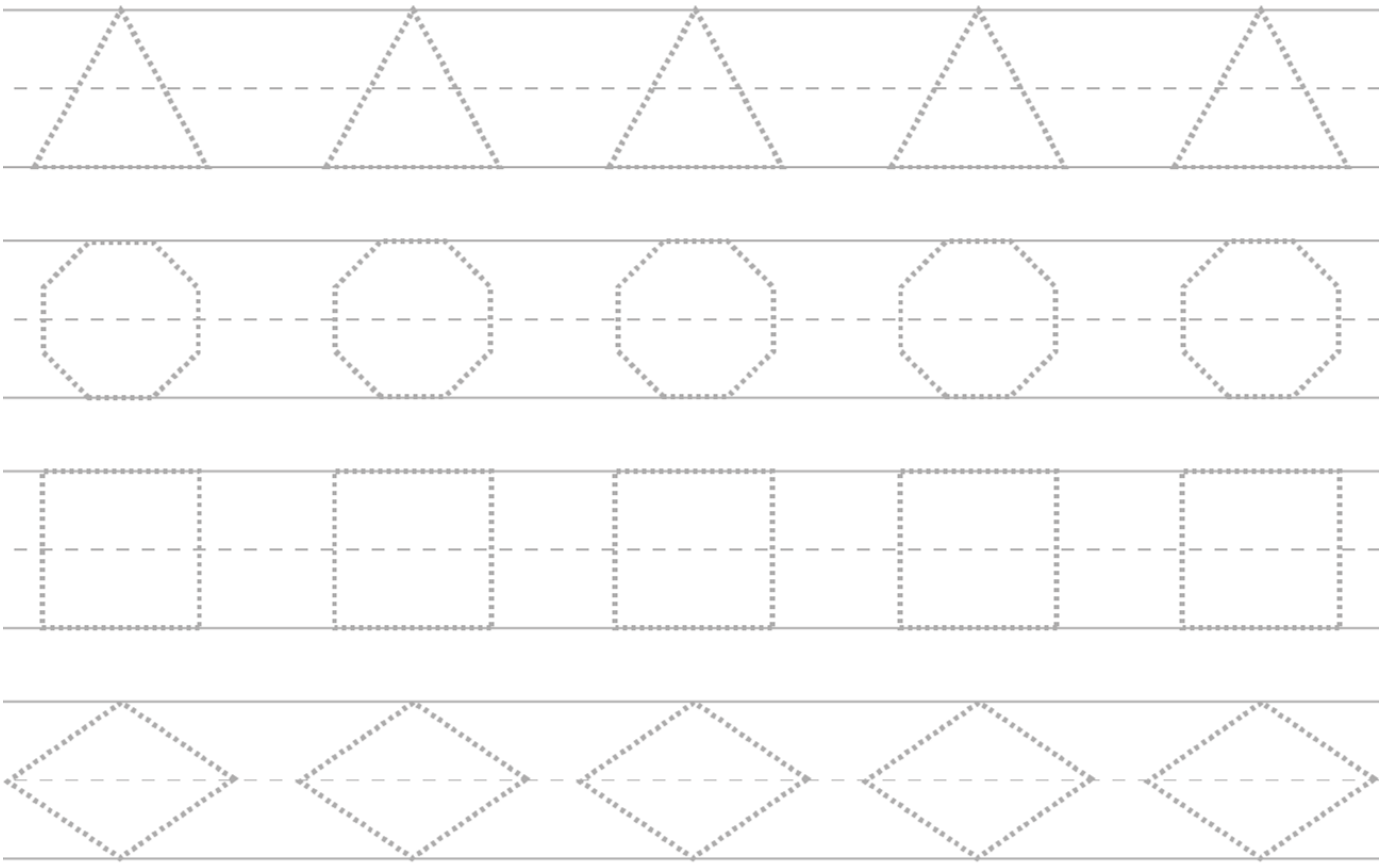